NAME _____ DATE _____

ADDITIONS

Solve the facts by recording make ten solutions with number bonds. Then draw a line connecting each one with the number sentence showing how you added the remaining ones to ten.

1) 9 + 7

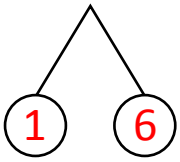

10 + 8

2) 8 + 9

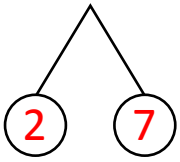

10 + 7

3) 9 + 9

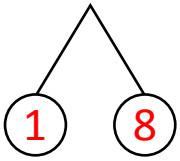

10 + 6

4) 7 + 9

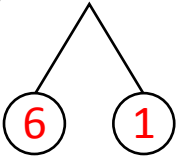

10 + 5

5) 8 + 7

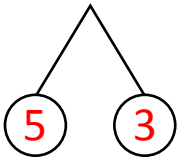

10 + 3

6) 9 + 4

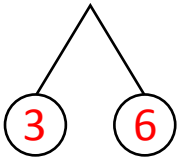

10 + 6

edubuzzkids.com © 2015. All Rights Reserved.